Name Date

HALVES OF SHAPES SHEET 1

½

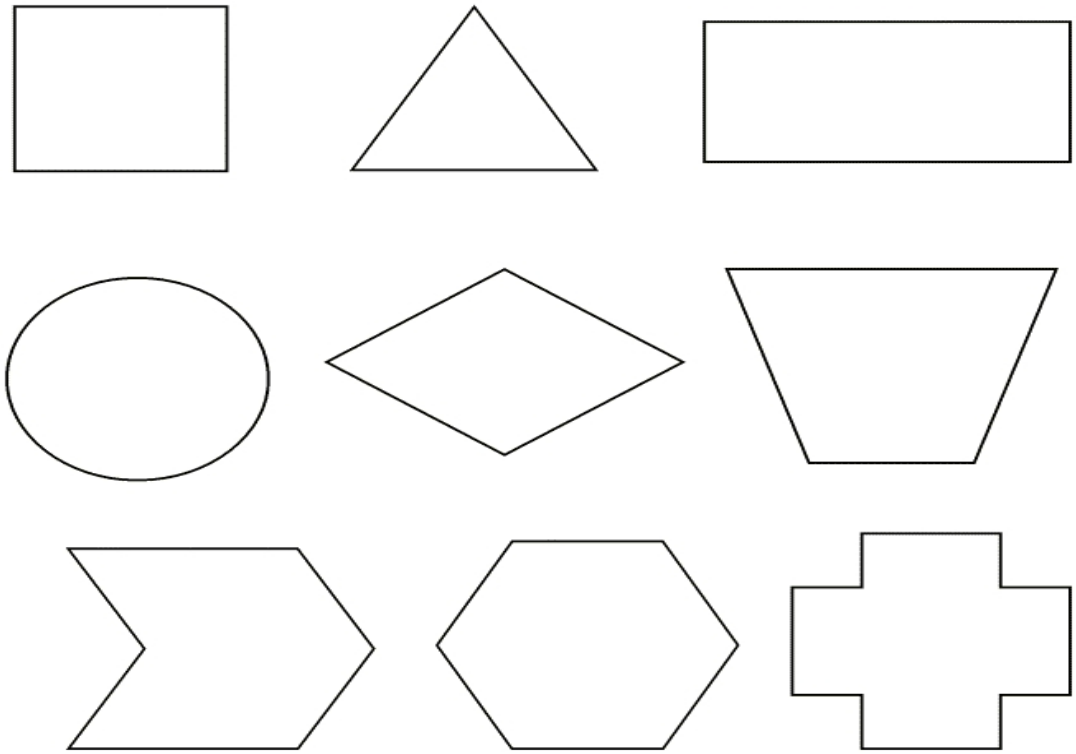

Shade in a half of each of the shapes below.

Remember – when you halve a shape, you split it into two **equal** parts.

©2010 Math Salamanders Ltd.
MATH-SALAMANDERS.COM