Irregular Shape Worksheet

Directions: You must show your work by sectioning off each shape inside the irregular shape. Then find the individual areas before adding them to solve the total area and perimeter.

Find the area:

1.

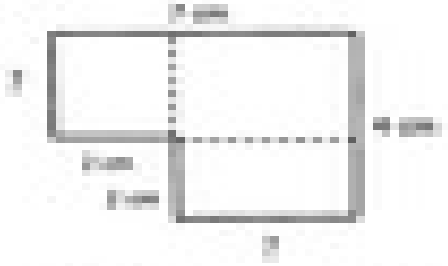

A=
P=

2.

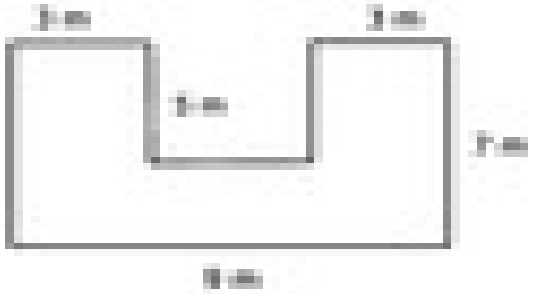

A=
P=

3.

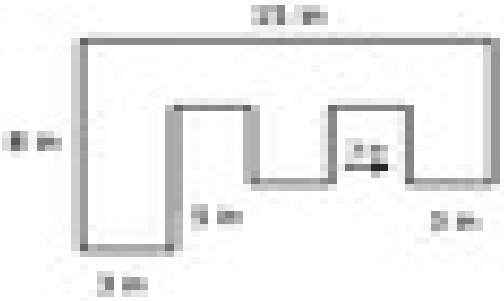

A=
P=