



Mathematics: Angles and Area

101




What fraction of the circle is shaded?

102




What fraction of the circle is shaded?

103




What fraction of the circle is shaded?

104




What fraction of the circle is shaded?

105



What fraction of the circle is shaded?

106



What fraction of the circle is shaded?