Directions: Determine the perimeter of each shape by adding together the sides and finding the total.

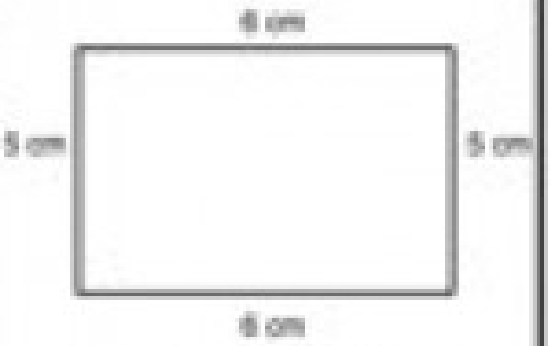

The perimeter of this shape is

_____ sq. cm.

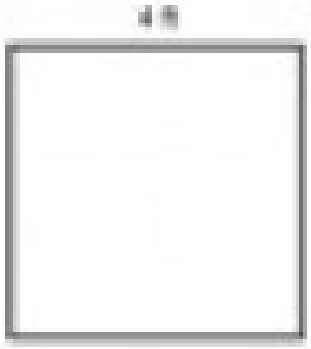

The perimeter of this shape is

_____ sq. ft.

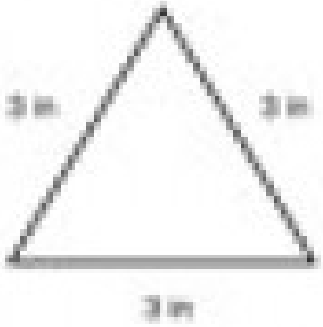

The perimeter of this shape is

_____ sq. in.

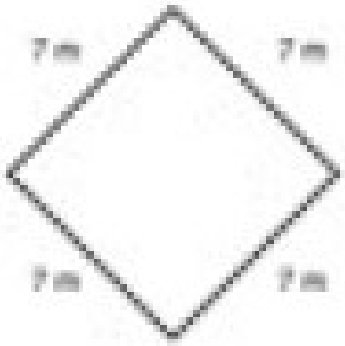

The perimeter of this shape is

_____ sq. m.