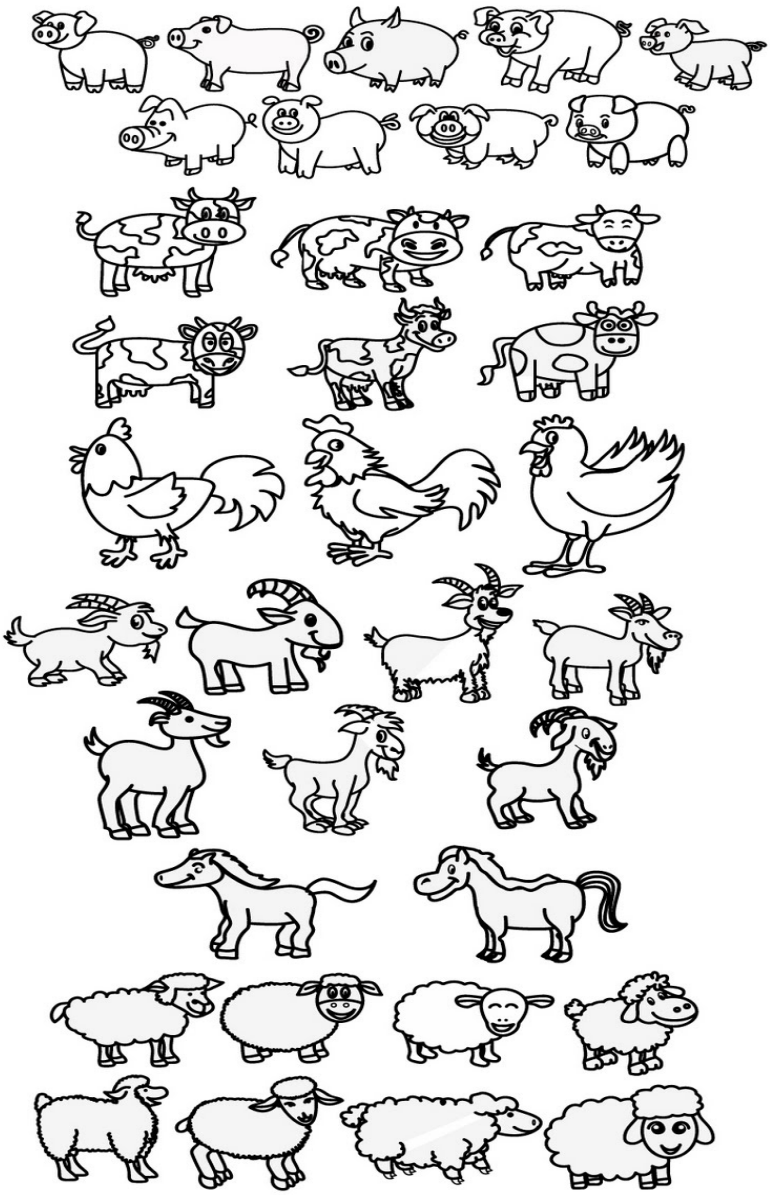

How many pigs?

How many cows?

How many chickens?

How many goats?

How many horses?

How many sheeps?