TELLING TIME TO THE NEAREST 5 MINUTES

NAME: _____

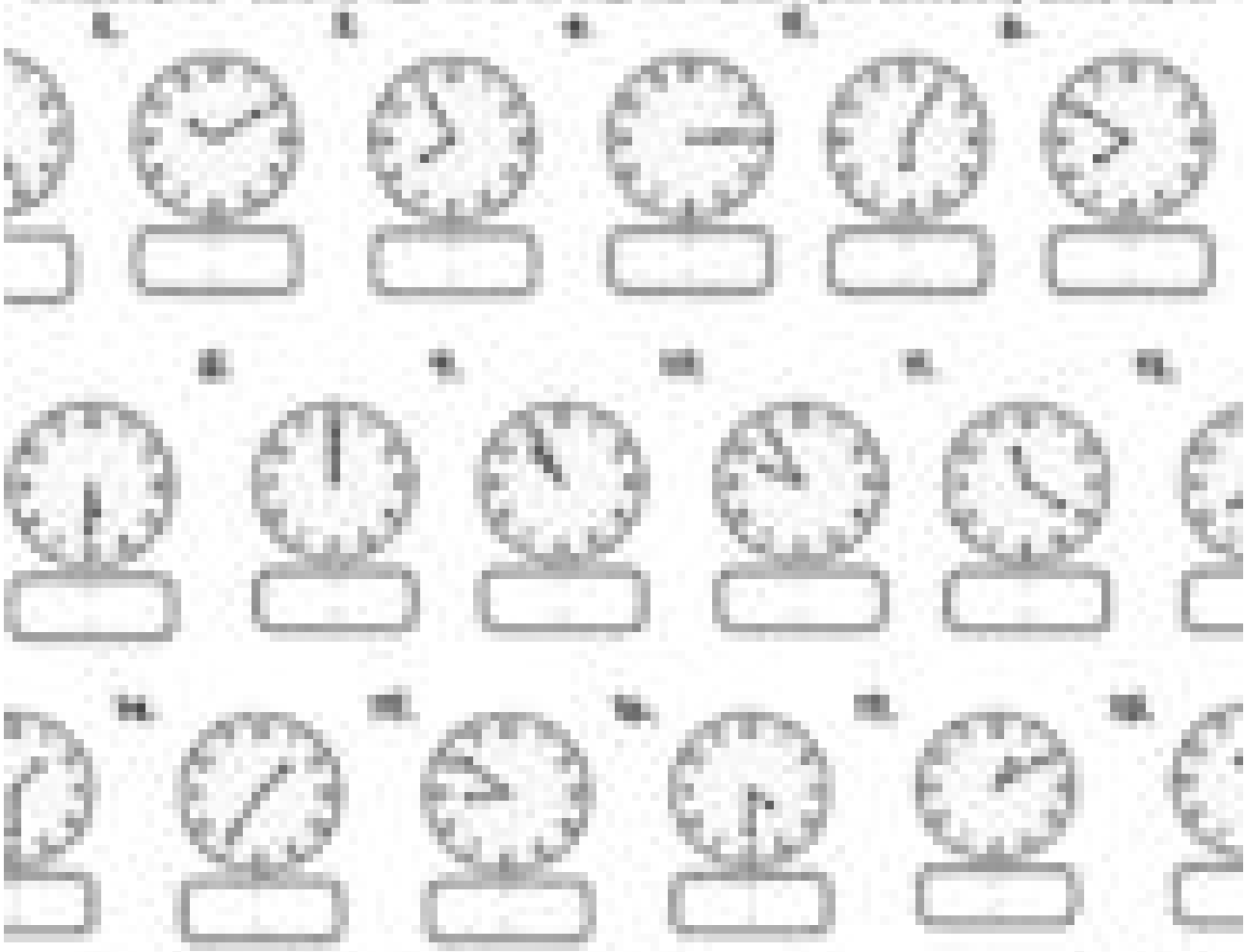

DIRECTIONS: WRITE THE TIME IN DIGITAL FORM (HOURS:MINUTES) BACK UPON