Name: _____ Date: _____

Atomic and Mass Numbers

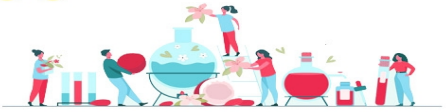

Graph each linear equation.

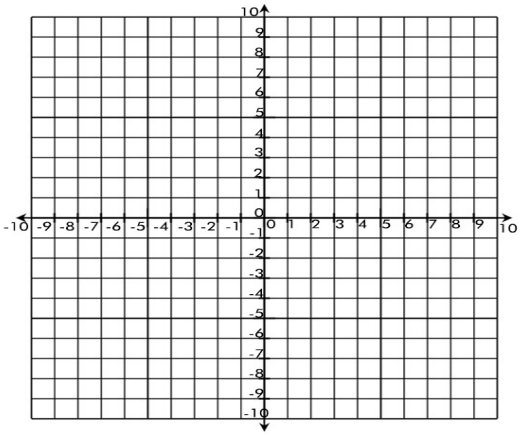

$y > 4x - 4$

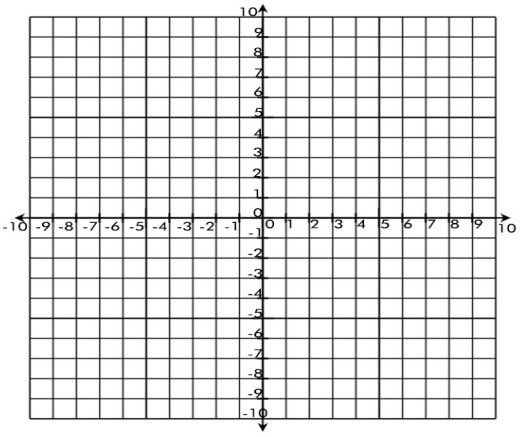

$y > \frac{1}{9}x - 4$

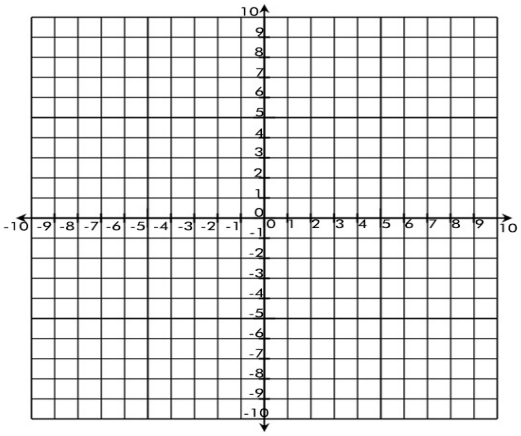

$y > \frac{7}{9}x - 4$

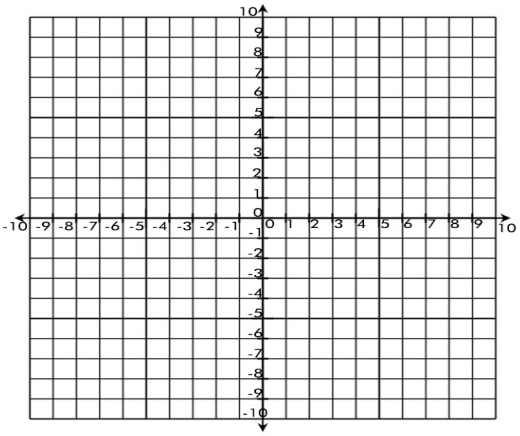

$y > \frac{8}{7}x + 8$