Domino Dot Addition Worksheet 1
Item 3711-1

Name _____

Domino Dot Addition

Worksheet 1

Write an addition equation to represent the dots in the top section and the dots in the bottom section of each domino.

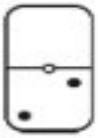

Example.

Dots in top section.

0 + 2 = 2 Total of all dots.

Dots in bottom section.

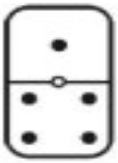

_____ + _____ = _____

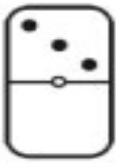

_____ + _____ = _____

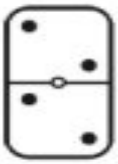

_____ + _____ = _____

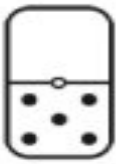

_____ + _____ = _____

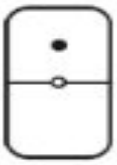

_____ + _____ = _____

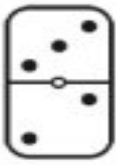

_____ + _____ = _____

Copyright ©2012 T. Smith Publishing. All rights reserved.