Name: _____

Find. Count. Write

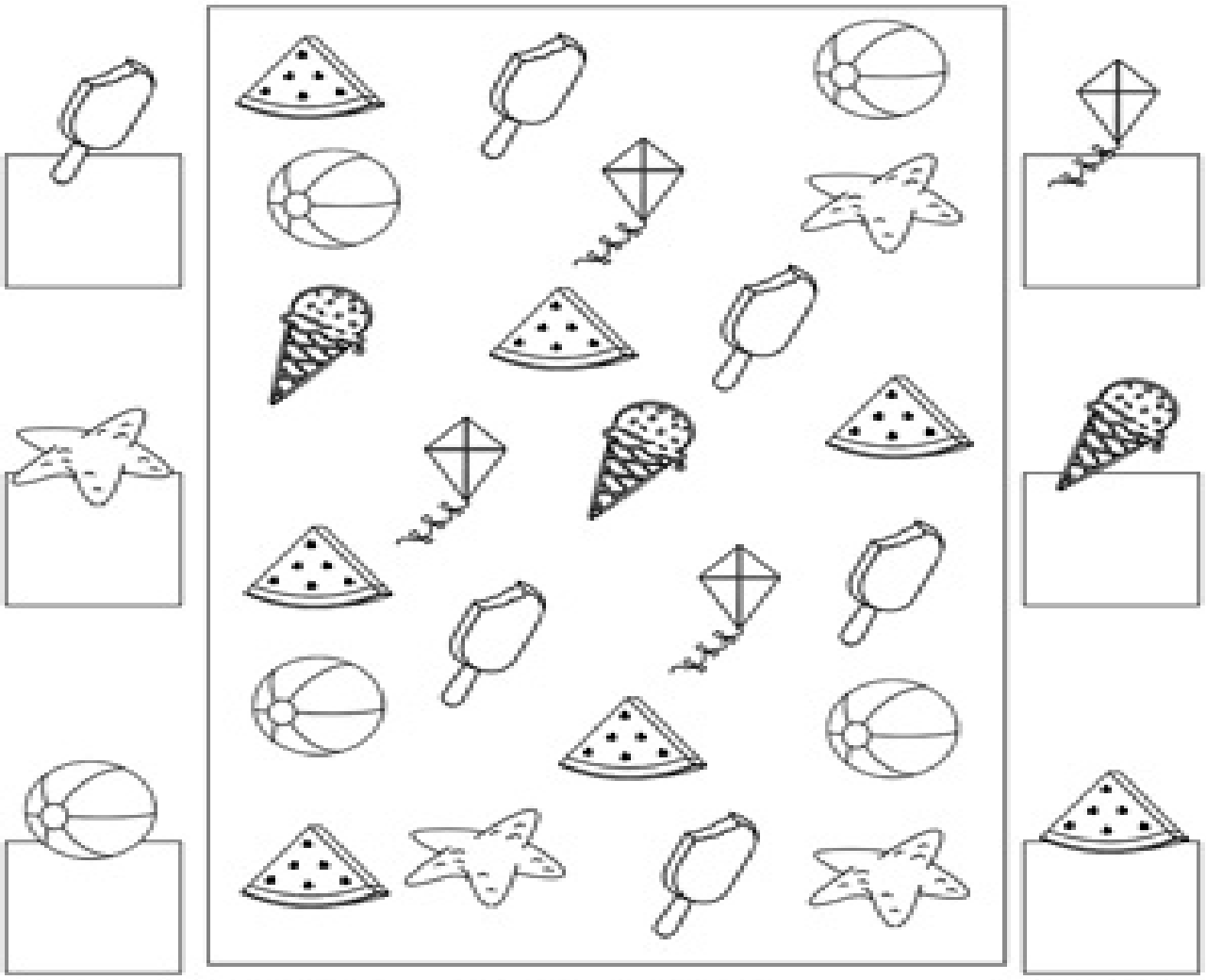

Count and write the total number of each item listed below.

Copyright www.myteachingstation.com