Name: _____

Measuring to the Nearest Half Inch

Measure the length of each line segment to the nearest half inch.

a.

b.

c.

d.

e.

f.

g.

h.

i.

j.

k.