Name _____

More, Less or Equal Worksheet

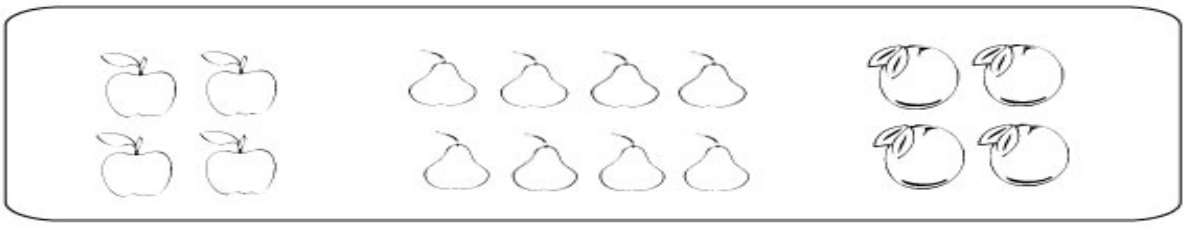

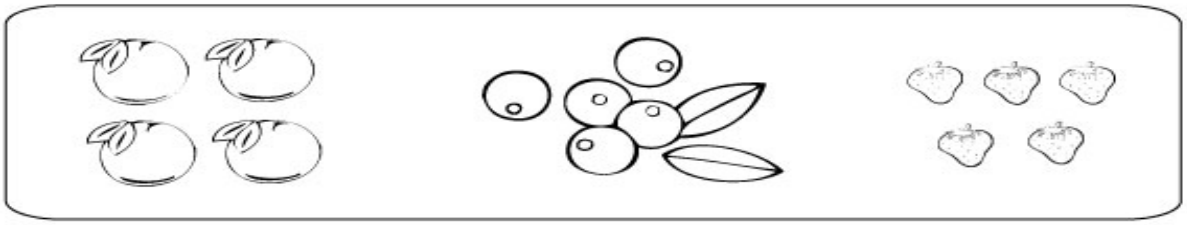

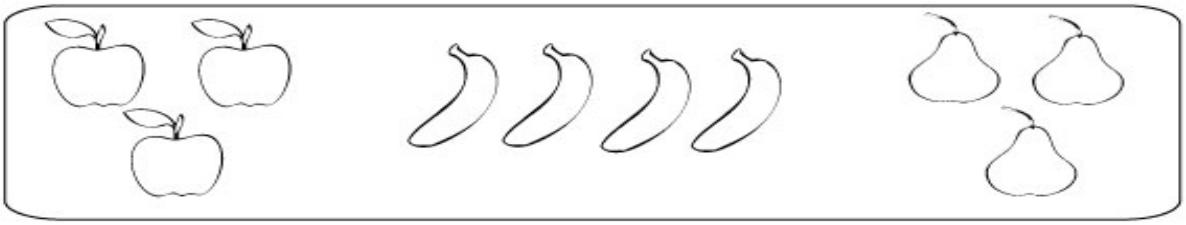

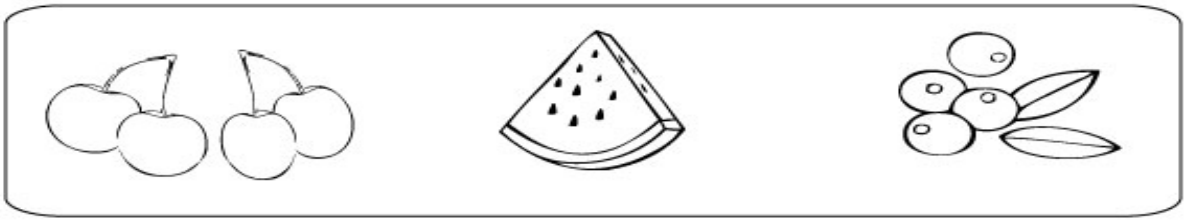

Directions: In each box, circle the two groups that have equal amounts.