

















Add and write the answer.

	+		=	13
	+		=	
	+		=	
	+		=	
	+		=	
	+		=	
	+		=	
	+		=	