3D Shape Properties Name _____

Write a description for each shape. Think carefully about their properties.

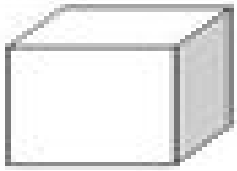	This 3D shape is a _____. It has
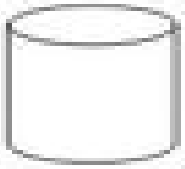	This 3D shape is a _____. It has
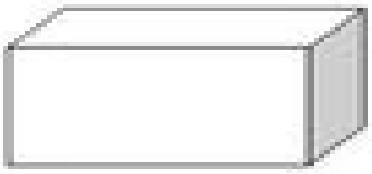	This 3D shape is a _____. It has
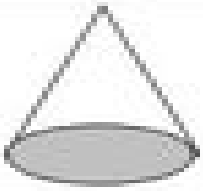	This 3D shape is a _____. It has
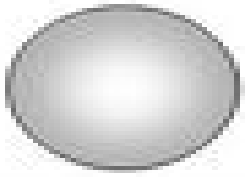	This 3D shape is a _____. It has

Cube	Cylinder	Cuboid	Cone	Sphere