Name _____ Date _____

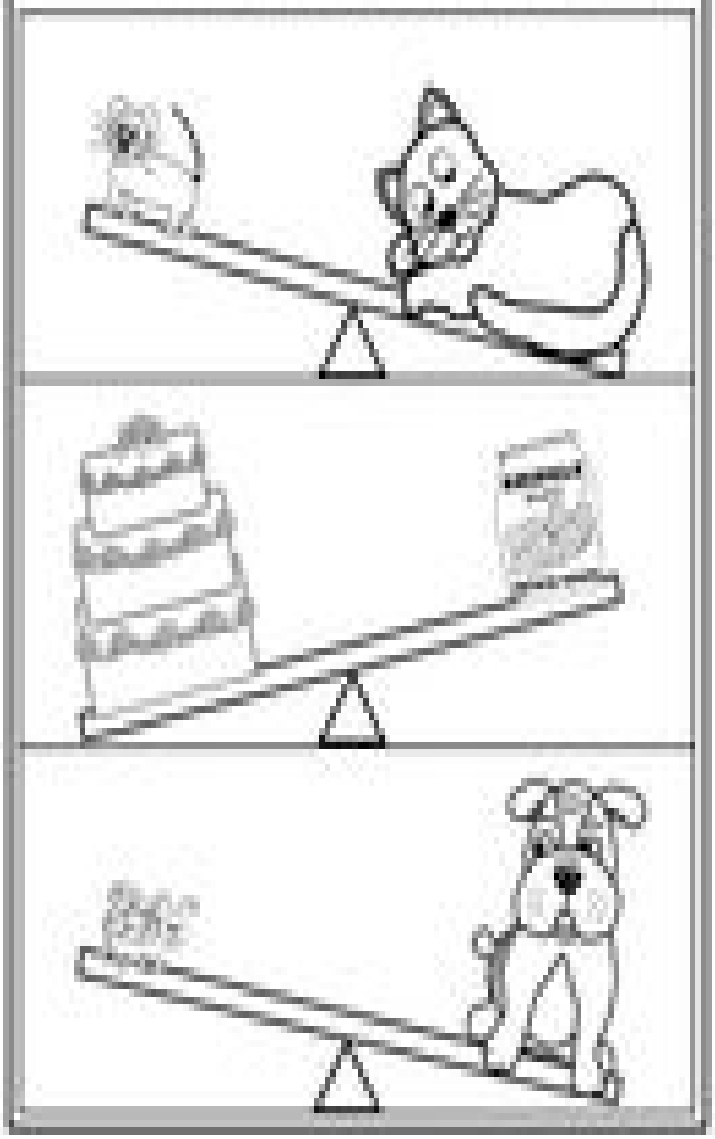

In each pair, color the object that is heavier.

weight

When we measure the weight of something, we find out how heavy it is.

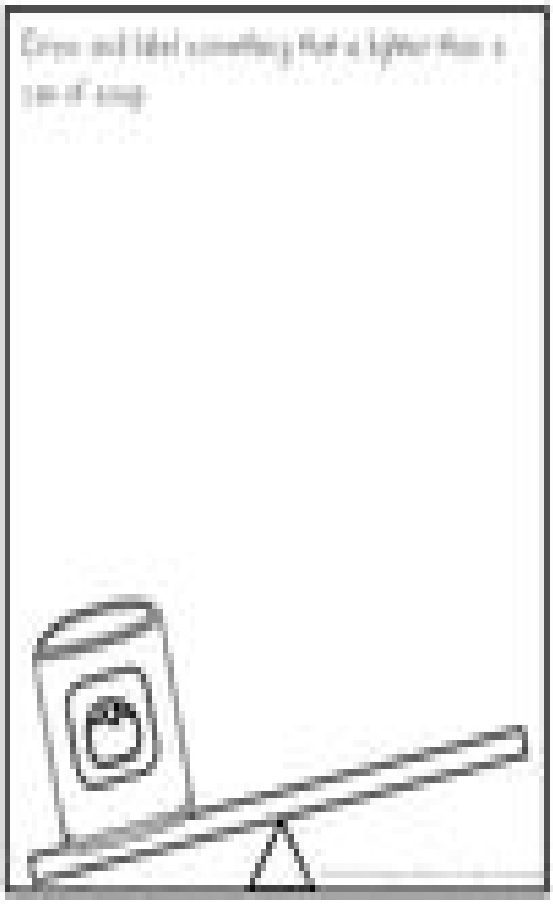

Draw and label something that is lighter than a can of soup.