NAME_____**DATE**_____**PER.**_____

AREA & VOLUME OF CYLINDERS and SPHERES

Find the indicated value for each of the following. Give EXACT answers

1. LA = _____ TA = _____ V = _____	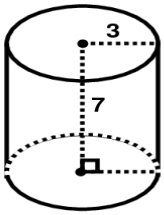
2. LA = _____ TA = _____ V = _____	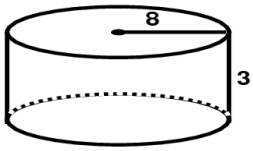
3. LA = _____ TA = _____ V = _____	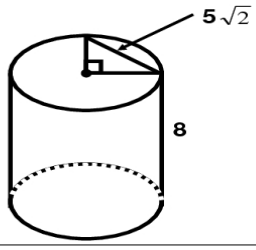
4. SA = _____ V = _____	Sphere with a radius of 9 cm.
5. SA = _____ V = _____	Sphere with <u>diameter</u> = 4m.