Where Is It?

Write the direction **left** or **right**.

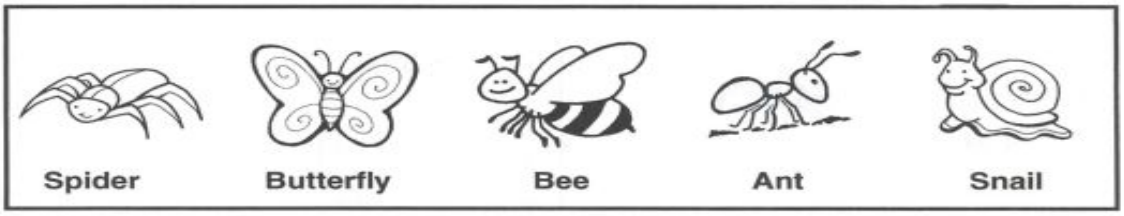

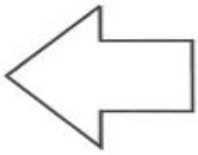

Left

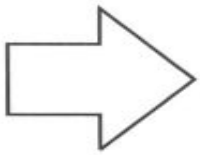

Right

1. The 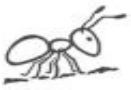 is to the _____ of the 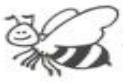 .

2. The 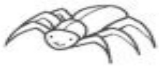 is to the _____ of the 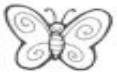 .

3. The 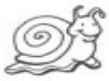 is to the _____ of the 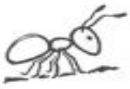 .

4. The 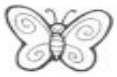 is to the _____ of the 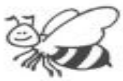 .

5. The 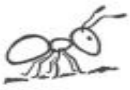 is to the _____ of the 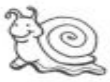 .

© Teacher Created Resources, Inc.