Name _____

Measurement
Weight

More Chores!

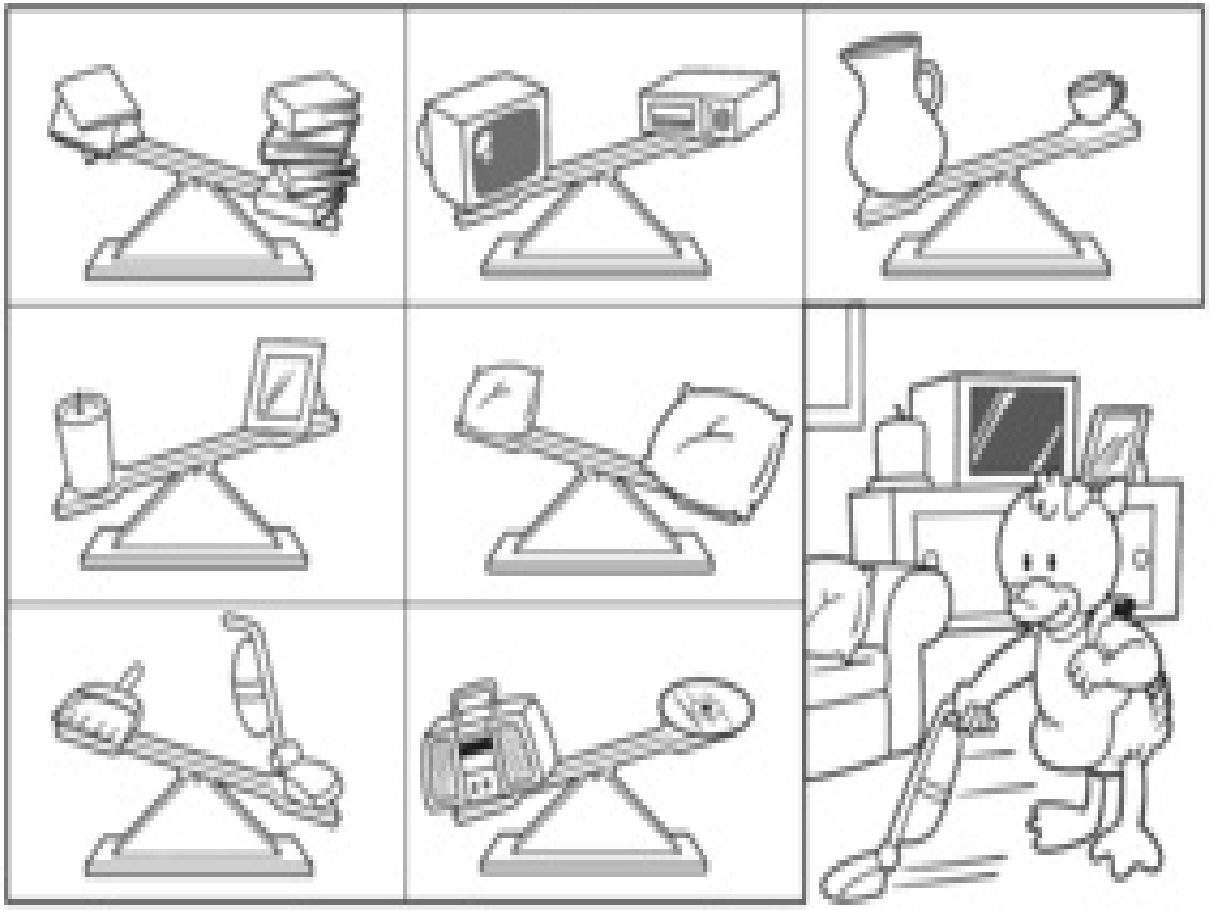

Color the item in each box that weighs **more.**