SHAPE

Have a look at

Shape Challenge

Shape	Write the correct numbers		
	Faces	Sides	Corners

Rectangle

Square

Triangle