Name_____Date_____

Subtract the number of objects in the circle.

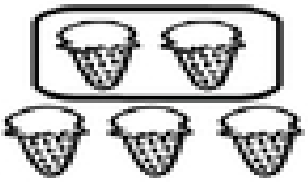

5 − 2 = ☐ s

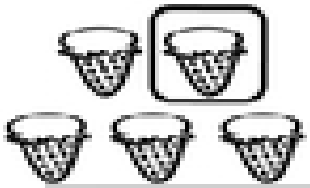

5 − 1 = ☐ s

© abcteach.com

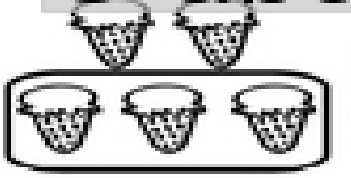

5 − 3 = ☐ s

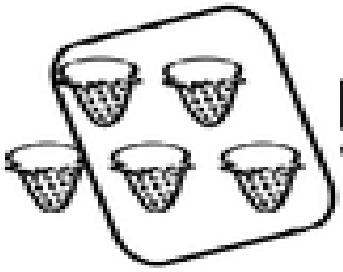

5 − 4 = ☐ s