3D Shape Properties

Name _____

Write a description for each shape. Think carefully about their properties.

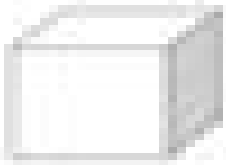	This 3D shape is a _____ It has
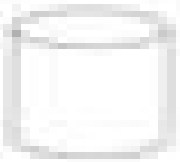	This 3D shape is a _____ It has
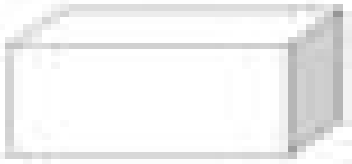	This 3D shape is a _____ It has
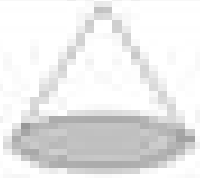	This 3D shape is a _____ It has
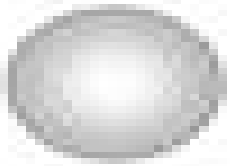	This 3D shape is a _____ It has

Cube **Cylinder** **Cuboid** **Cone** **Sphere**