





1. **Identify the shape in the box.**
2. **Write the name of the shape in the box.**
3. **Write the number of sides of the shape in the box.**

| | |
|--|---|
|  |  |
|  |  |

4. **Write the name of the shape in the box.**
5. **Write the number of sides of the shape in the box.**