EnchantedLearning.com

Subtract Groups of Ocean Animals

Name_____

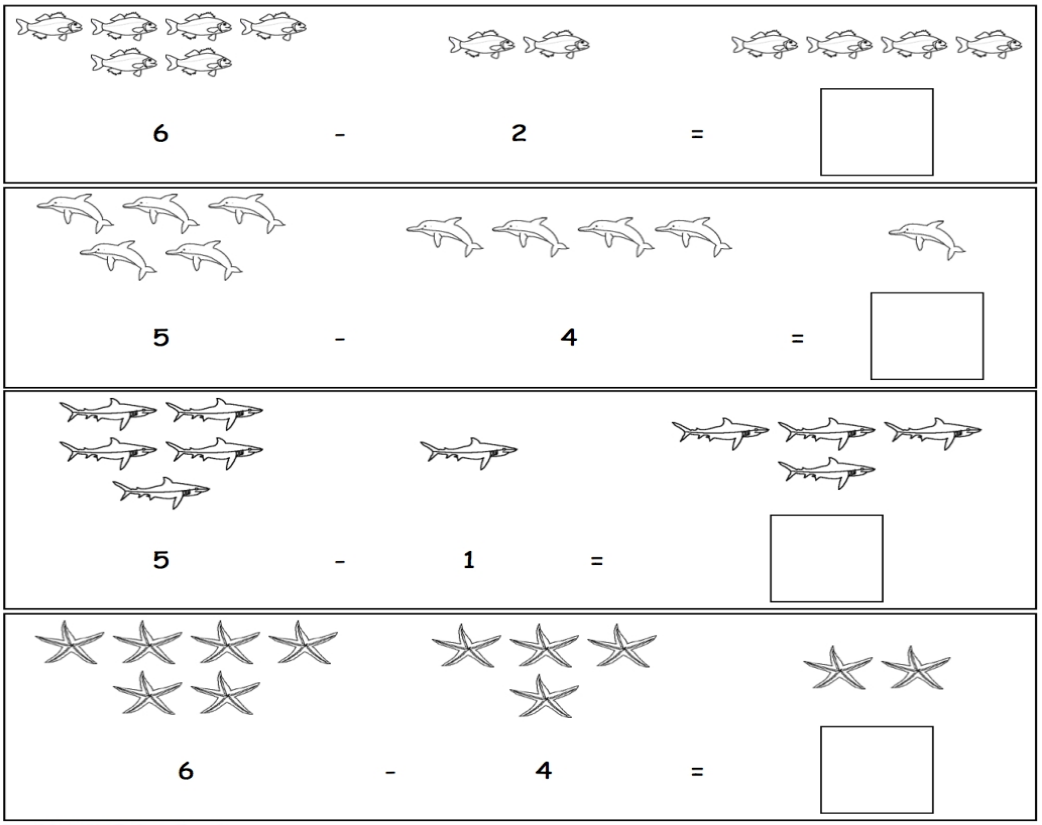

Subtract the groups of ocean animals and write the answers.

Copyright ©2012 EnchantedLearning.com