Name_____ Date_____

Missing Number Math

Fill in the blank with the missing number

1	2	
9	10	
4	5	
5	6	
12	13	
8	9	
17	18	
3	4	
14	15	
11	12	
6	7	
18	19	

Karen Pritchett 2014