Name _____ Date _____

MUSIC THEORY RHYTHM

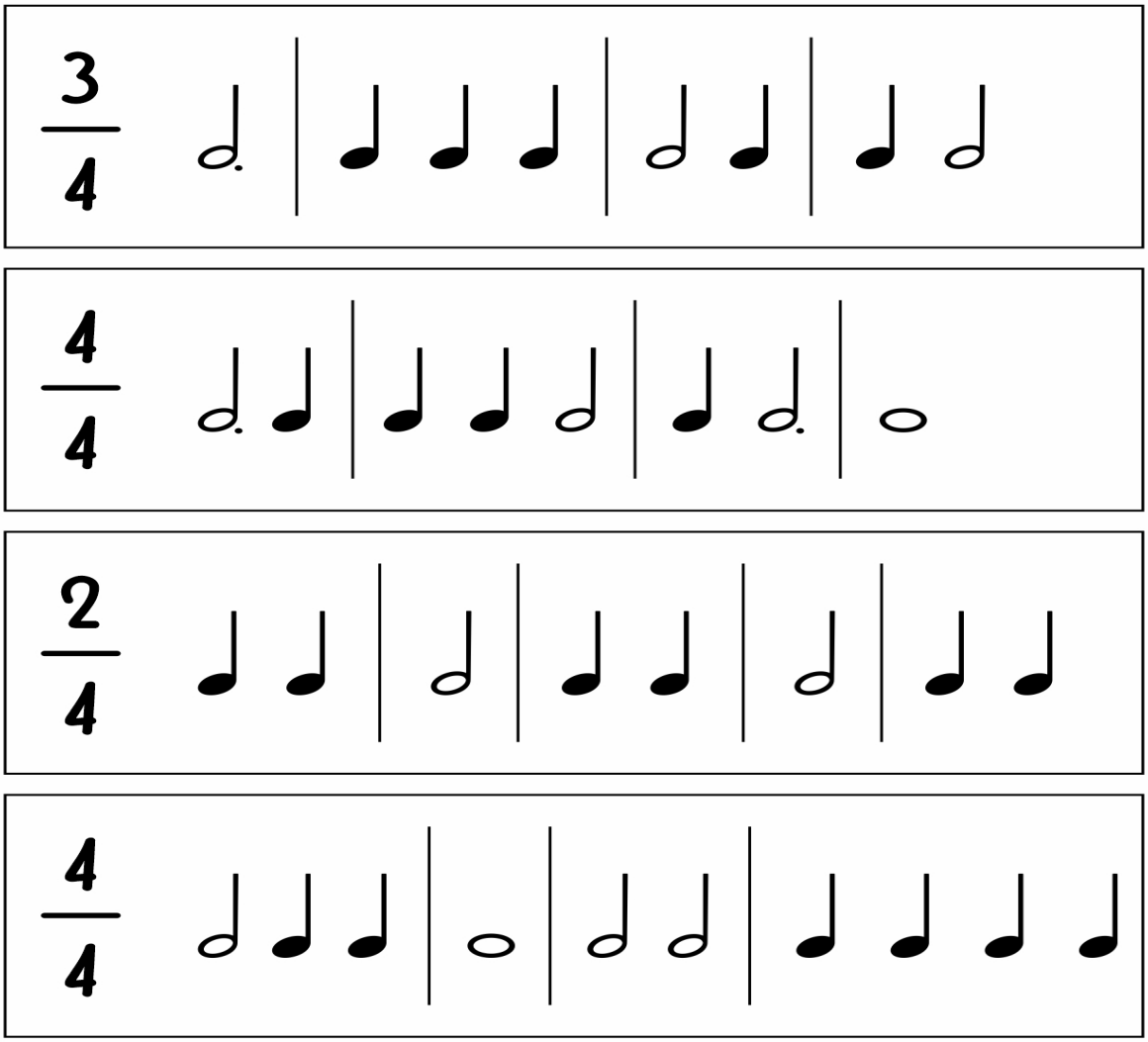

Write the count under each note.