


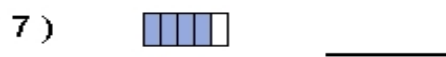

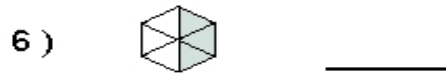
Name : _____

Score : _____

Teacher : _____

Date : _____

What is the Fraction of the Shaded Area ?



Copyright ©2009, 2012 T. Smith Publishing. All rights reserved.
Graphic © SuperImages Corp.