Name: _____

Subtracting up to 10

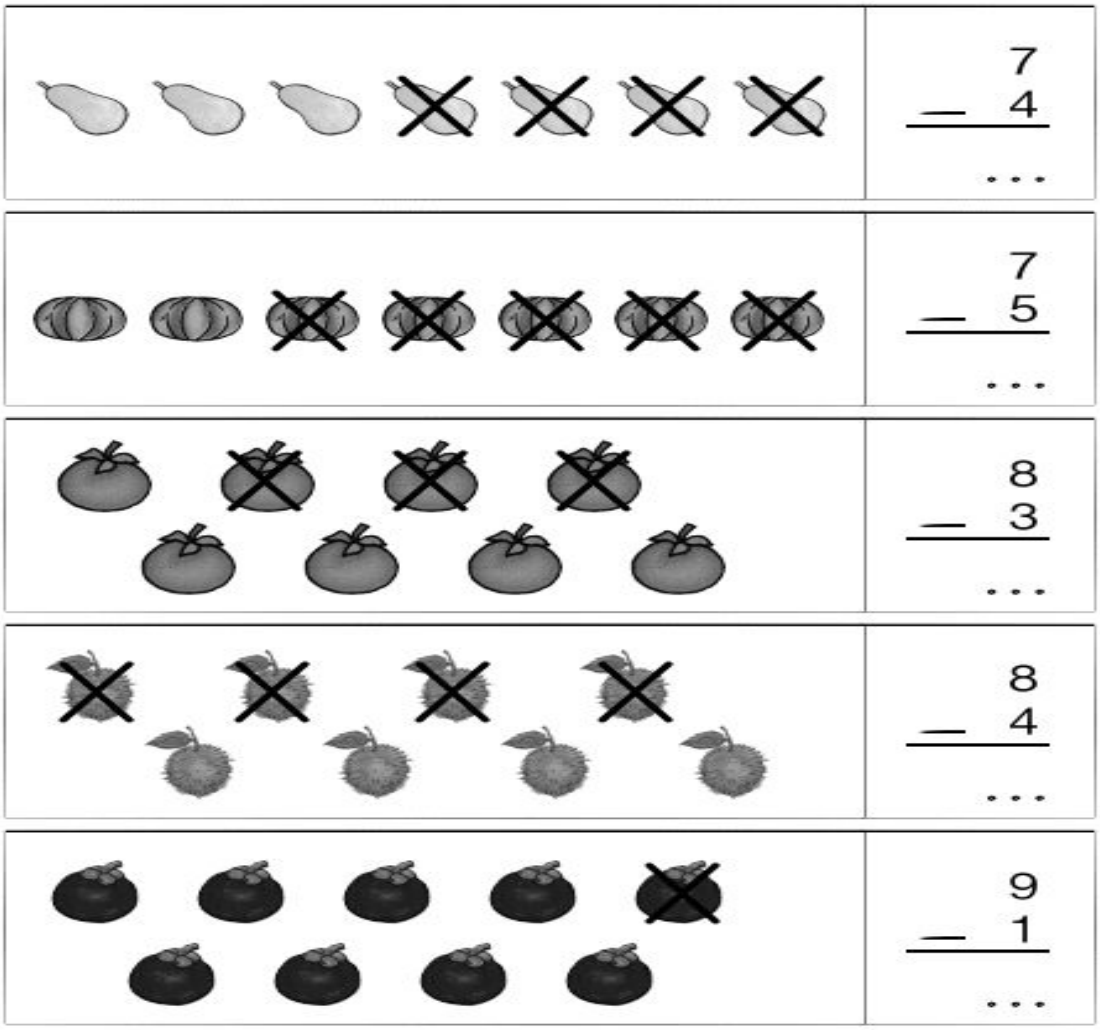

Subtract and write the correct number in the box.

	7 − 4 = ...
	7 − 5 = ...
	8 − 3 = ...
	8 − 4 = ...
	9 − 1 = ...

Copyright © 2010 www.preschoolmath.info. All right reserved.