NAME _____

HEART, HEART
WHAT'S THE MISSING PART?

Directions: Look at the number above the domino. How many more dots are needed on the domino to get to that number? Draw and show. Draw and show. Draw and show.

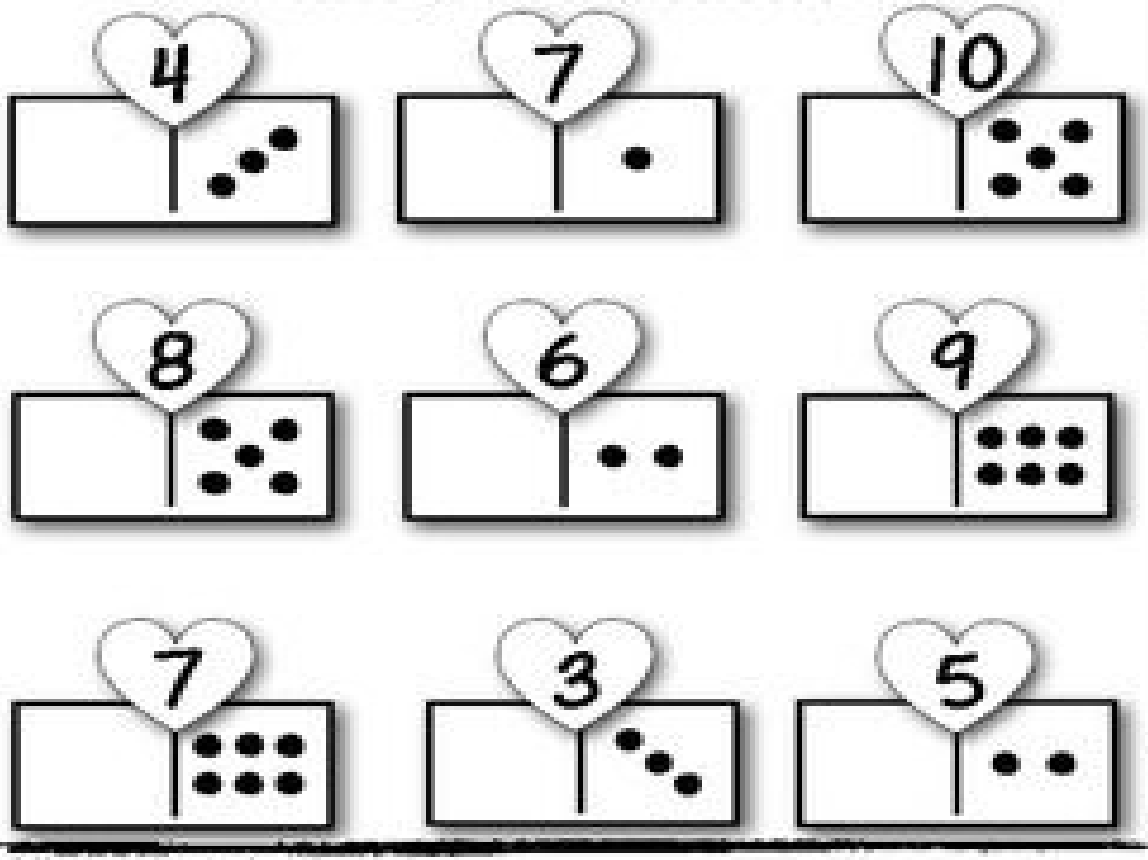

Write or draw to show

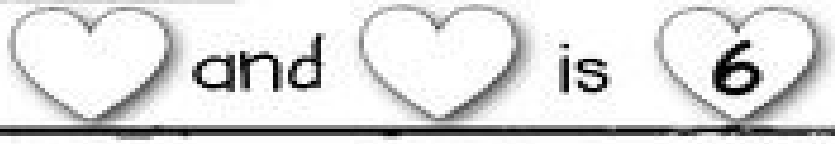