Name_____ Date_____

Subract:

4 − 1 = ____	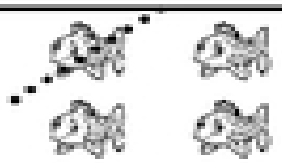
3 − 3 = ____	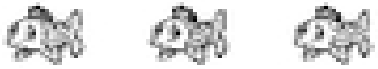
4 − 2 = ____	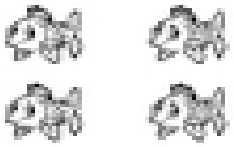
5 − 2 = ____	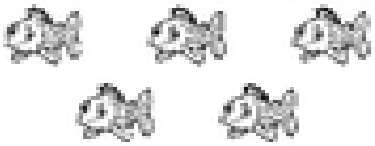
2 − 1 = ____	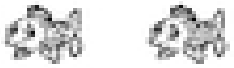
4 − 3 = ____	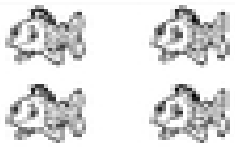

Copyright 2010 abcteach.com