EnchantedLearning.com

Subtract Groups of Flowers

Name_____

Subtract the groups of flowers and write the answers.

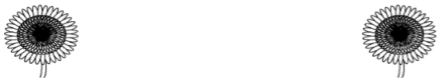

1 - 1 = ☐

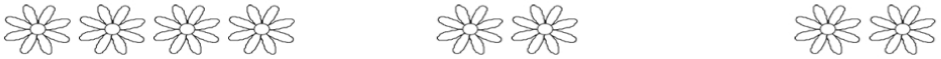

4 - 2 = ☐

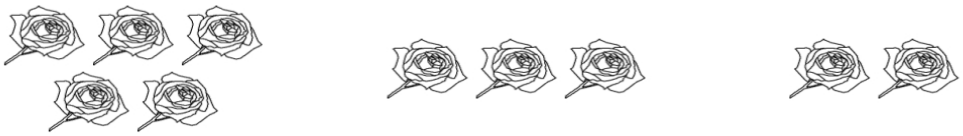

5 - 3 = ☐

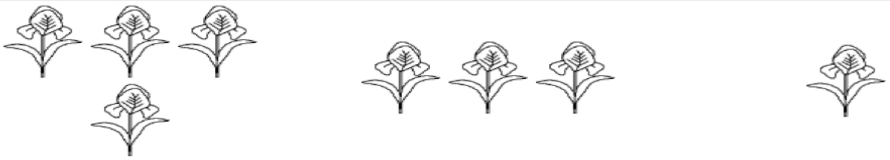

4 - 3 = ☐

Copyright ©2012 EnchantedLearning.com