Electric Circuits

Date: _____

Name: _____

Electricity flows in a circuit from the negative pole of a battery to its positive pole. The flow of electricity creates an electric current. There is a symbol to represent each component in an electrical circuit.

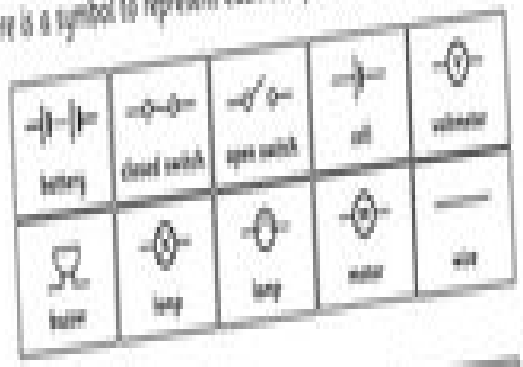

Label the circuit below.

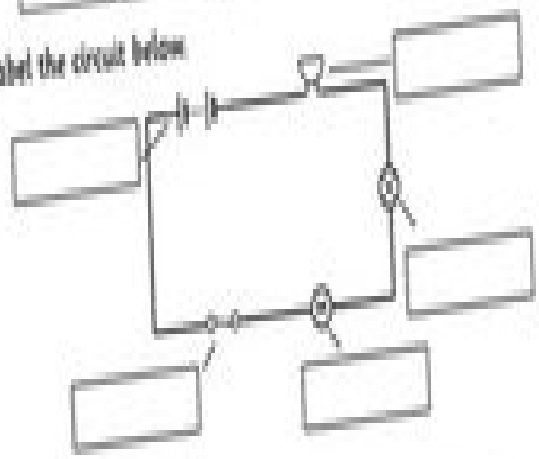

Complete the sentences.

The electric current leaves the _____ and passes through