[redacted]

# Balance Practice Sheet

Name_____
Date_____
Period_____

1. 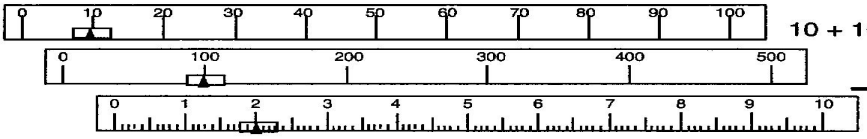

10 + 100 + 2.0 = _____

2. 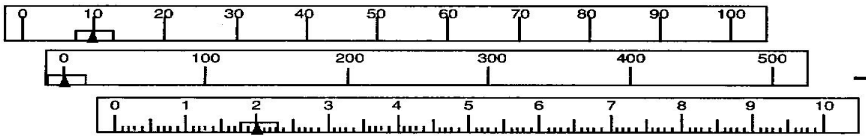

_____

3. 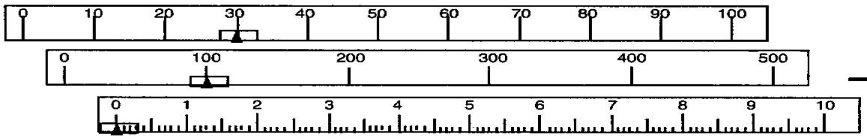

_____

4. 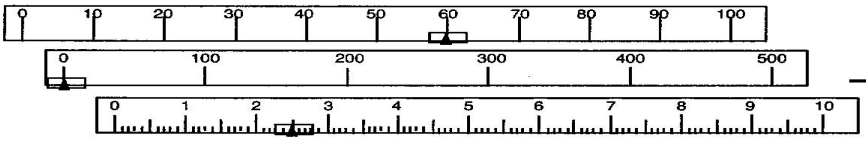

_____

5. 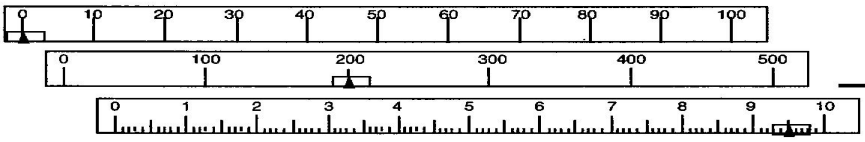

_____

6. 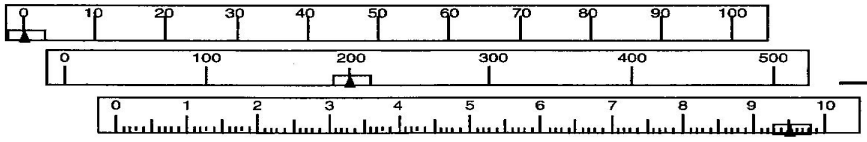

_____