SPACE Math

How many of each picture do you see? Add them up and write the number in the box!

7 + 8 = ☐

5 + 3 = ☐

8 + 4 = ☐

4 + 7 = ☐