Name: _____ Date: _____

Bohr Diagram Worksheet

Draw and complete the following Bohr Diagrams for the first twenty elements. Some have been set-up for you.

H							He
Li	Be	B	C	N	O	F	Ne
Na	Mg	Al	Si	P	S	Cl	Ar