Find the Missing Addend

Name: _____

4+__=10	9+__=11	__+7=8	9+__=9
__+9=14	4+__=8	5+__=12	6+__=9
__+5=10	__+3=12	7+__=14	__+2=12
9+__=13	__+4=12	__+2=13	11+__=12
7+__=8	__+6=6	7+__=12	1+__=11

Faith Wheeler © 2013 All Rights Reserved