How Many Snowflakes?

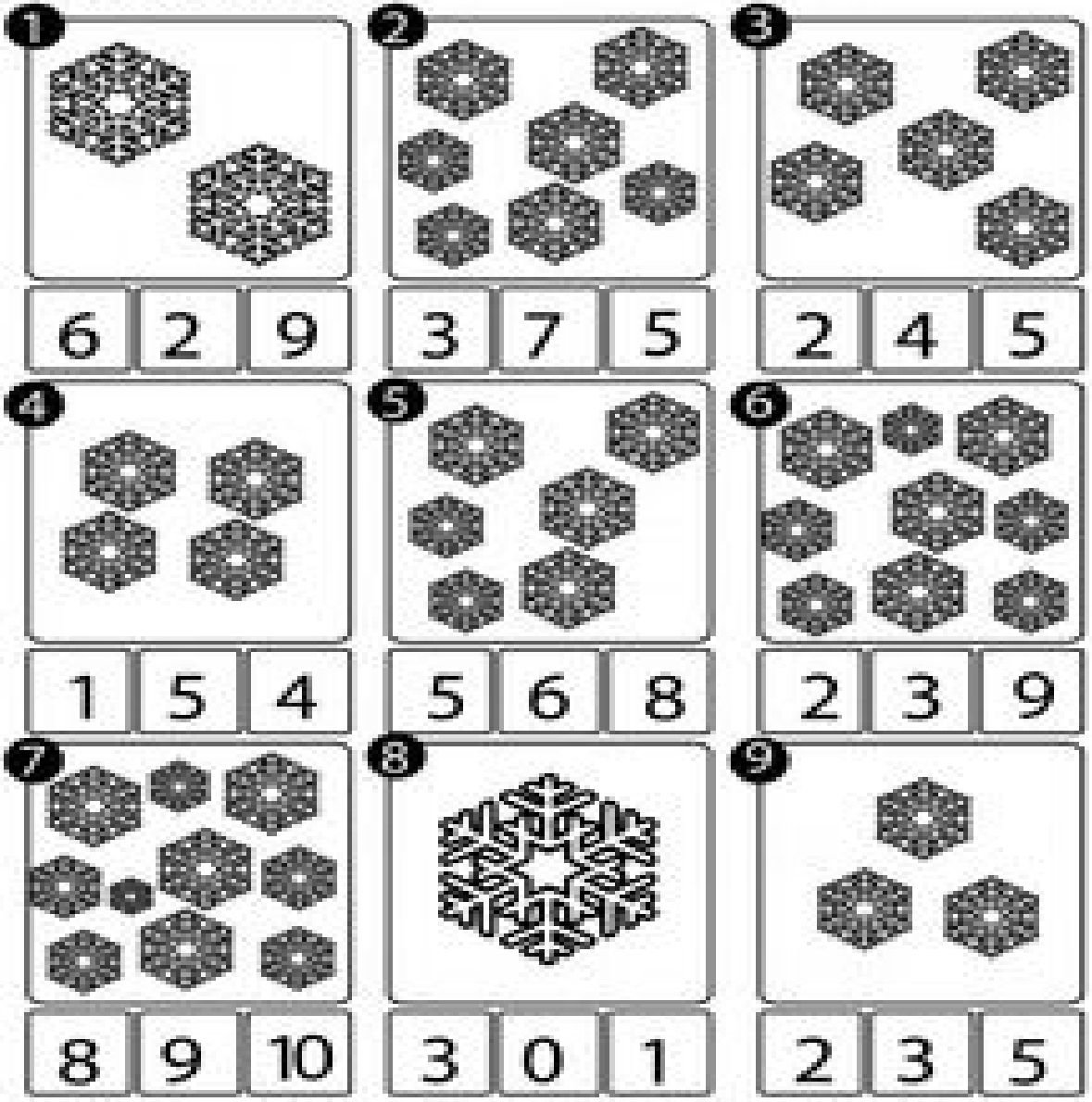

Instructions: Count, Circle