Name:

Chinese Dominoes

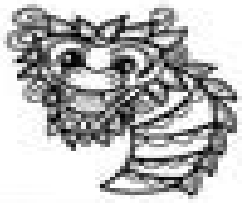

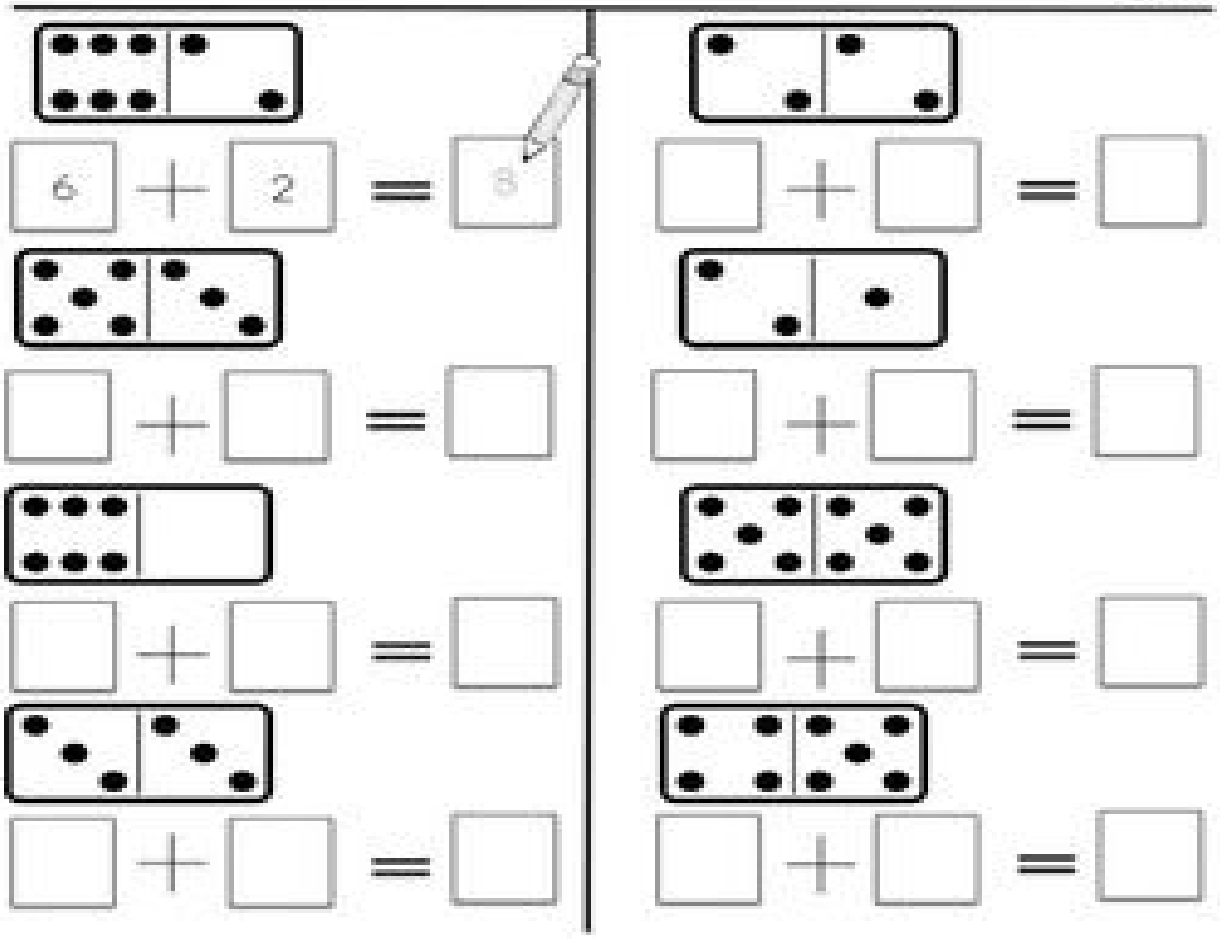

Found in China, the oldest domino sets date from around 1120 AD. Use the dominoes to write the addition sentence and answer.