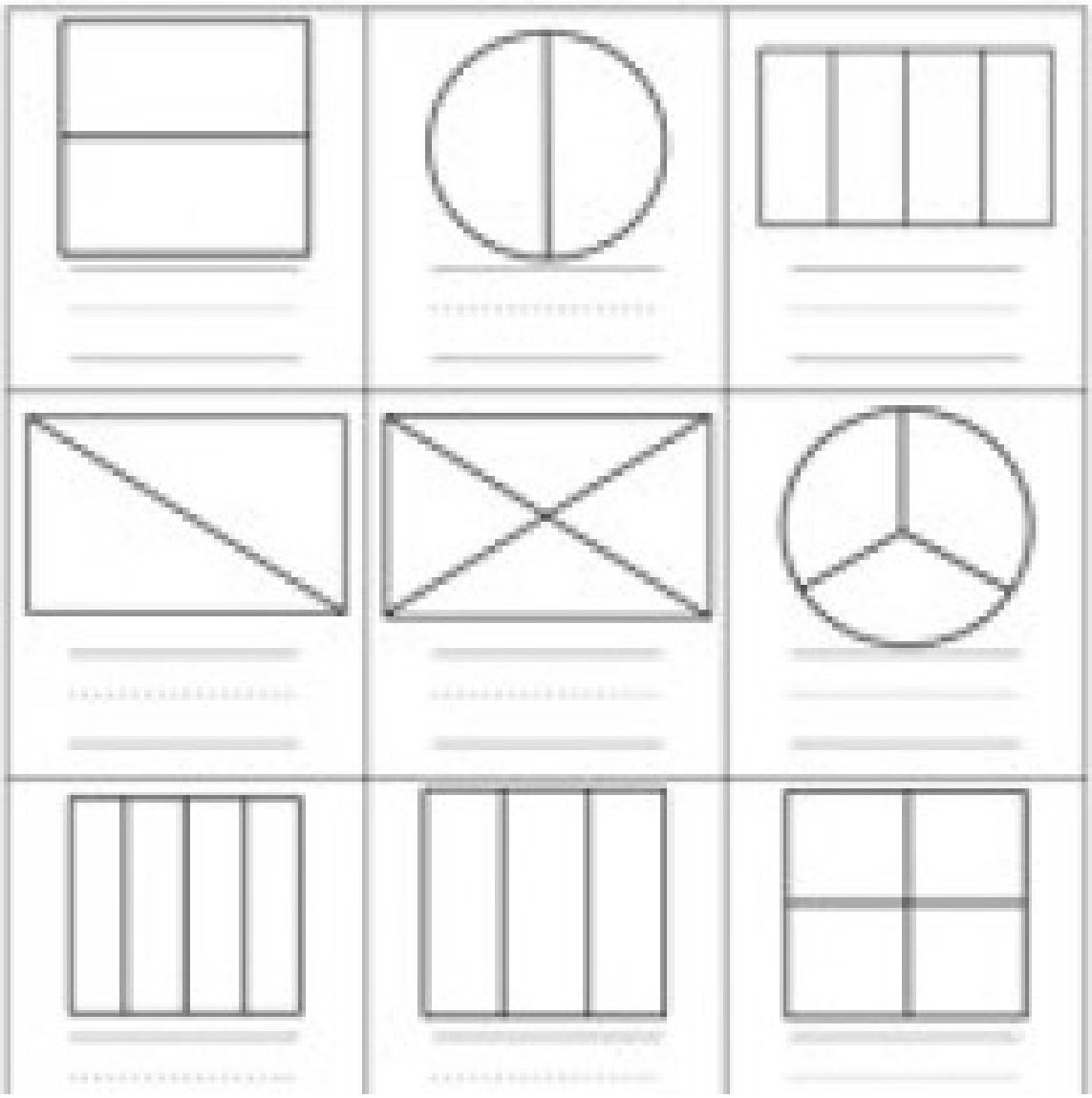

Directions: Write the word **halves**, **thirds**, or **fourths** under each picture to tell if the shape is split into halves or thirds.