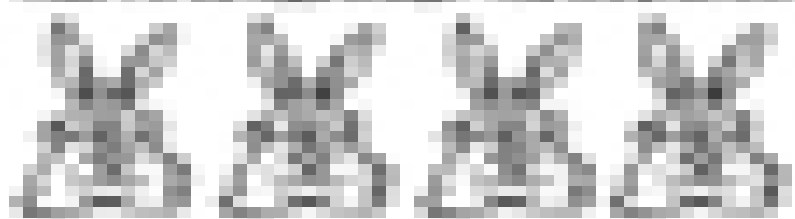


Number Order, Count and Add




Count the shapes and write the number.

How many



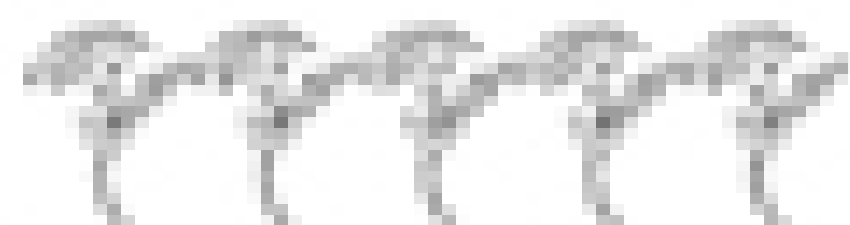
Count the shapes and write the number.

How many



Count the shapes and write the number.

How many



Count the shapes and write the number.

How many
