Perpendicular Lines (A)

Construct a line perpendicular to the segment through the unlabeled point.

1.

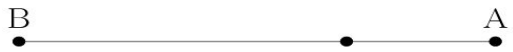

2.

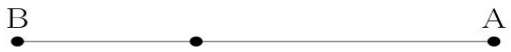

3.

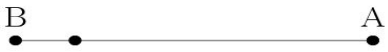

4.

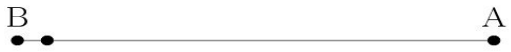