Name: _____

Worksheet #3

How many ways can you find to show 88 cents?

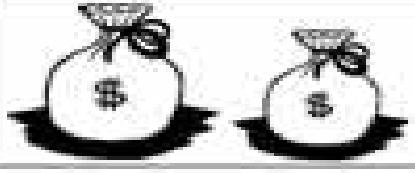	1 cent	5 cents	10 cents	25 cents
.88 ¢	83	1		
.88 ¢				
.88 ¢				
.88 ¢				
.88 ¢				
.88 ¢				
.88 ¢				
.88 ¢				
.88 ¢				
.88 ¢				
.88 ¢				
.88 ¢				

Score: /10