Geometry Assessment Pre-test/Post-test

Name:

Directions: Write the name of the shape below its picture.

rectangle hexagon	circle trapezoid	rhombus parallelogram	square triangle
_____	_____	_____	_____

Directions: Write the name of the 3-d shape below its picture.

prism cone	cylinder pyramid	sphere cube