Solid, liquid or gas?

Tick the correct box to show whether each material is a solid, liquid or gas.

Material	Solid	Liquid	Gas
Air			
Toothpaste			
Jam			
Steam			
Paper			
Water			
Salt			
Coca-Cola			
Milk			