Name: _____ Monday

Math Practice: 2-Dimensional Objects (4.G.1)

Draw points, lines, line segments, rays, angles, and perpendicular and parallel lines

Practice drawing each 2-dimensional objects below.

point	
line	
segment	
ray	
acute angle	
obtuse angle	
right angle	
straight angle	
parallel lines	
perpendicular lines	

Teachers Notebook

Created by T. Gent © 2014