Name: _____

Perimeter and Area

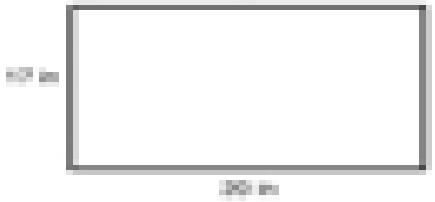

Directions: Find the perimeter and area for each shape.

Area = _____

Perimeter = _____

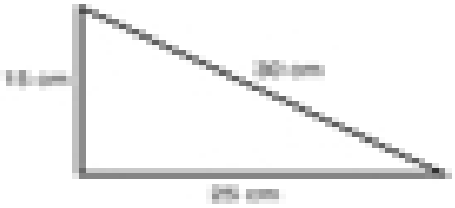

Area = _____

Perimeter = _____

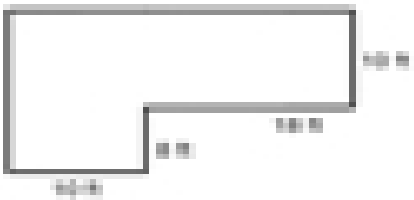

Area = _____

Perimeter = _____

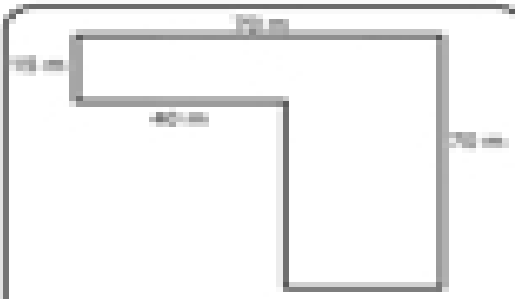

Area = _____

Perimeter = _____

© www.HaveFunTeaching.com