Name_____Date_____

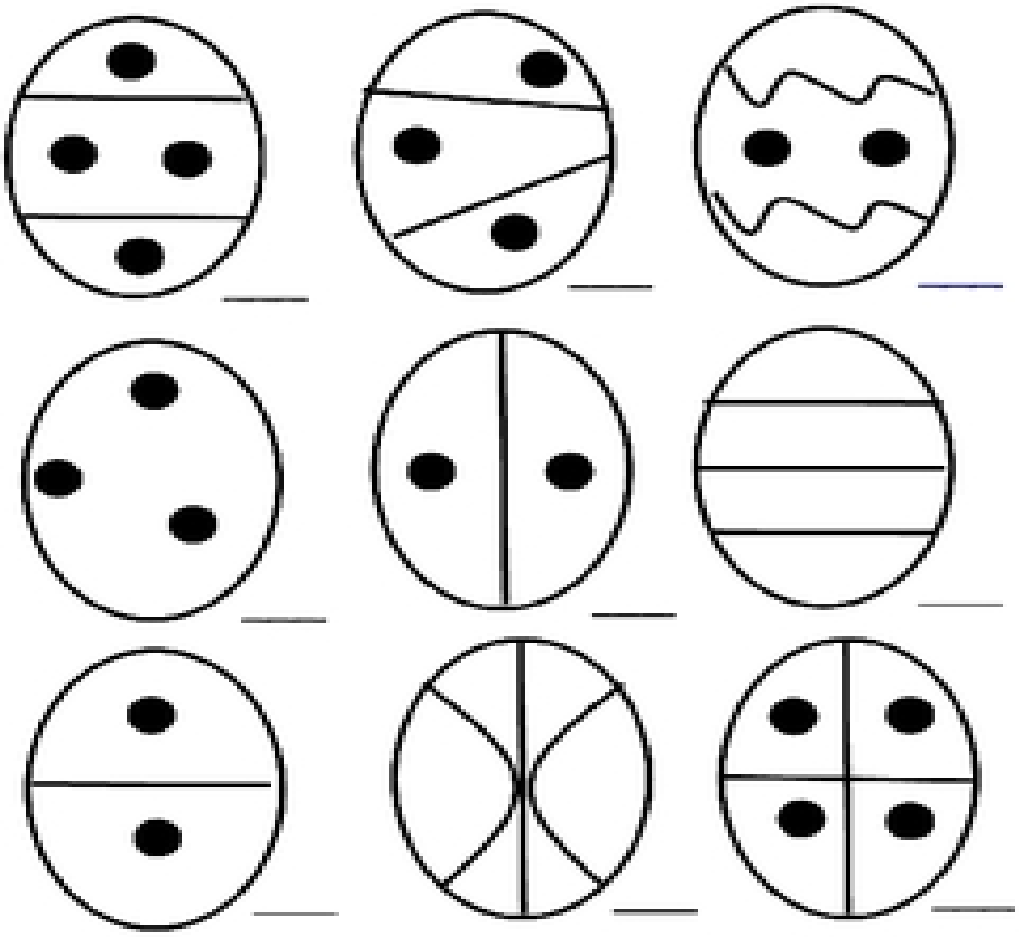

Are they symmetrical? Write YES or No.

copyright abcteach.com