Name: _____

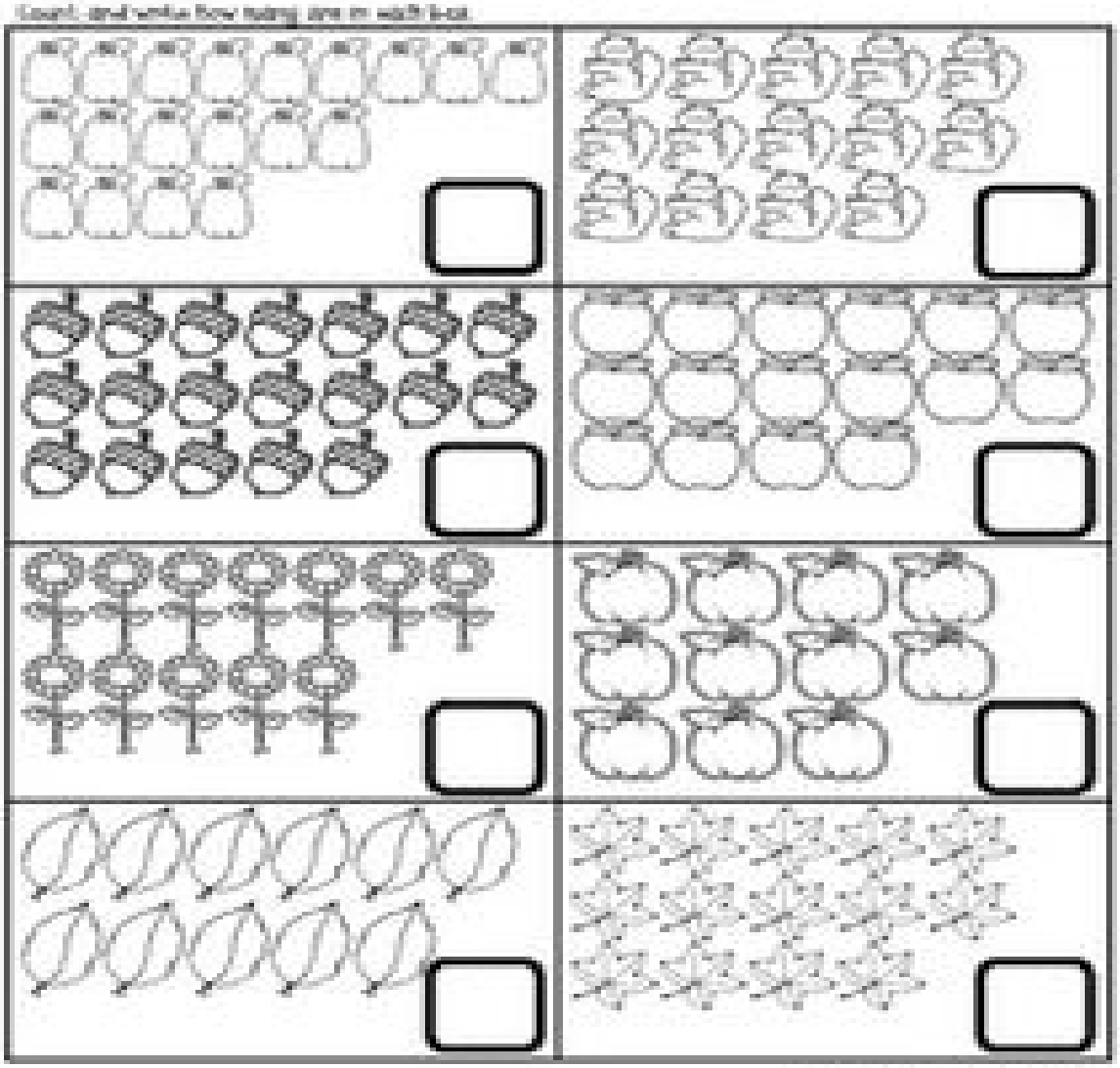

Count and write how many are in each box.

© Teacher Tools Plus – 2013