NAME: _____

DOMINO NUMBER SENTENCES

Directions: Look at both sides of the domino. Write a number sentence that tells about the domino.

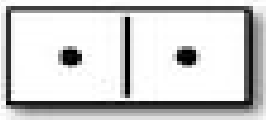

1 + 1 = 2

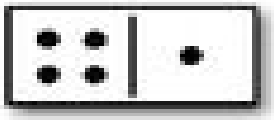

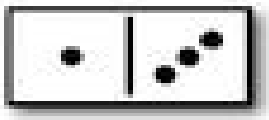

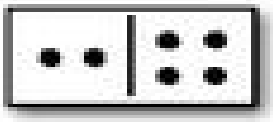

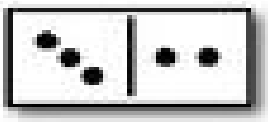

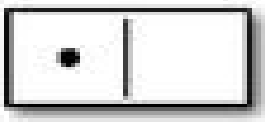

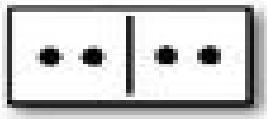

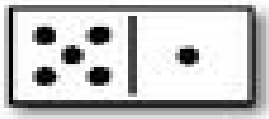

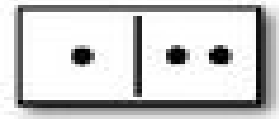

Bonus: Show your own number sentence on the back!