Name: _____

Look at each array. Write the multiplication fact represented by each array.

1. 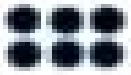

_____ * _____ = _____

2. 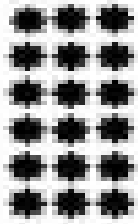

_____ * _____ = _____

3. 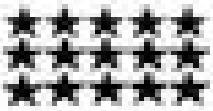

_____ * _____ = _____

4. 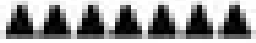

_____ * _____ = _____

Draw an array for each multiplication problem.

5. 4 x 3 = _____

6. 7 x 3 = _____

7. 4 x 2 = _____

8. 5 x 5 = _____