K.CC.B.4.c Name:

School Blocks

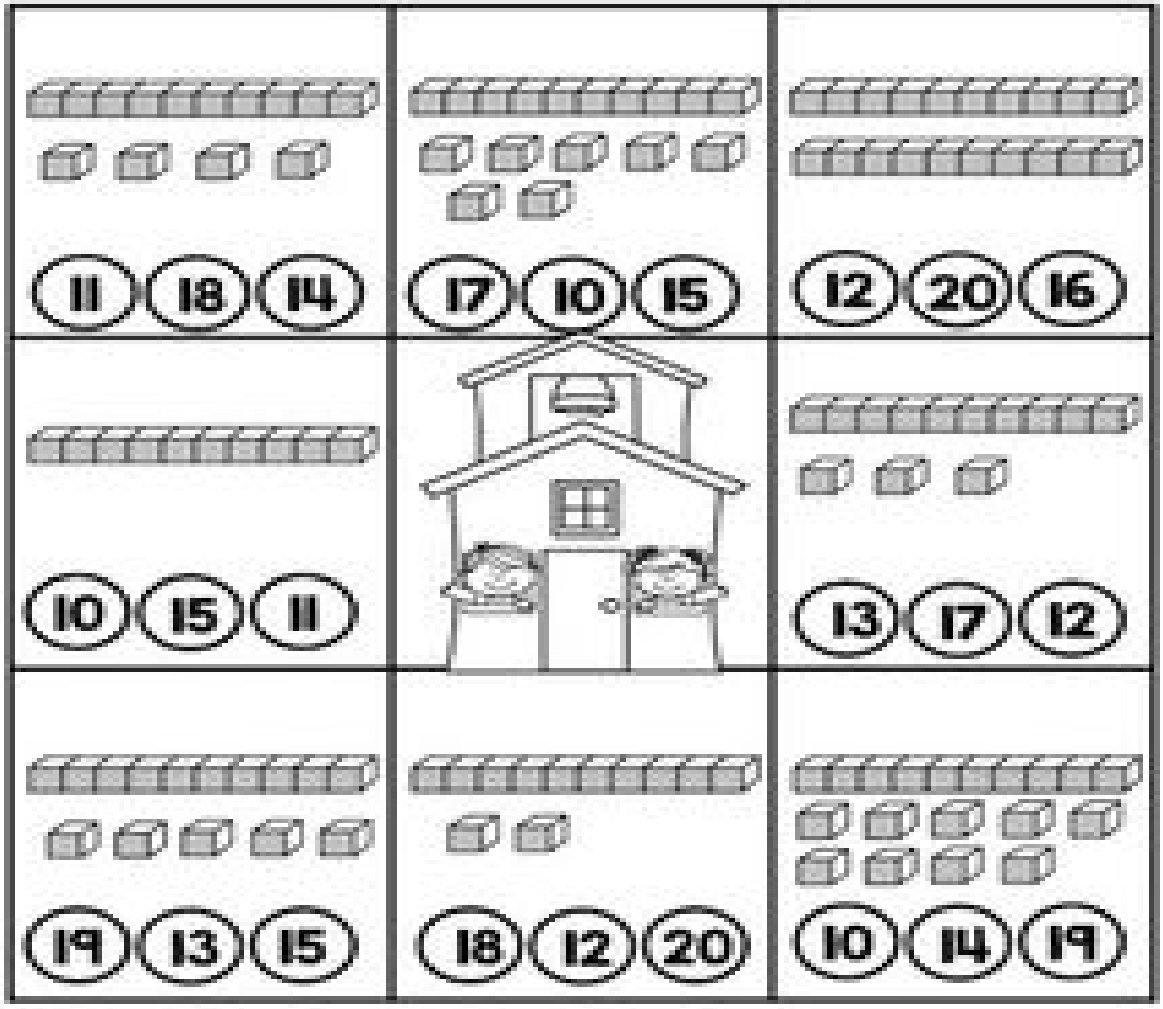

Count the base ten blocks and color the correct answer.