Name: _____

Picture Addition

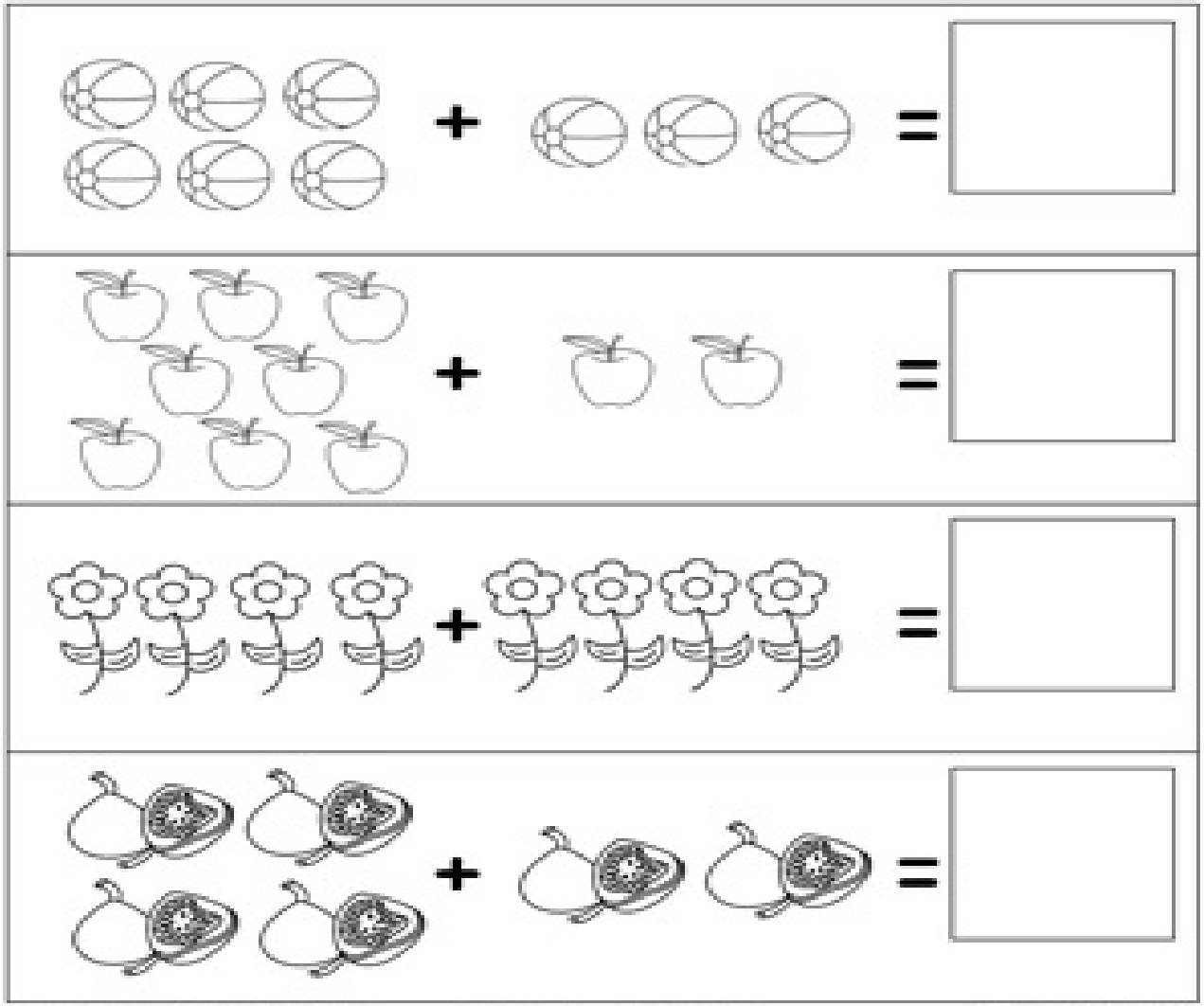

Count, add and write the correct number in the box.

Copyright www.myteachingstation.com